Note: The description was changed in september 2013!

During this multi, the following 'smokkel' traditionals can be found: Kasteel Cranendonck and Bijen- en bloementuin De Immenhof. Furthermore the route passes Het dondert en het bliksemt and Het verdwenen zwembad.

The Landscape Park

This walk will show you all the beauty of the Cranendoncksche Bosch and Buulder Broek areas. Here you will find the old, almost forgotten cultural landscapes of Brabant.

WP1 | N 51° 18.238' - E005° 35.344'

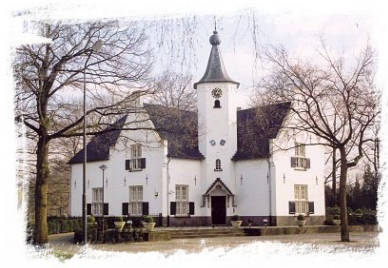

Nobleman Engelbert van Horne inherited some land near Maarheeze in the 13th century. The real castle of Cranendonck was probably build because of him. In 1673 French forces distroyed the castle.

Near the grounds of the destroyed castle a farm was replaced by a villa in 1899 and a tower was added in 1917. This villa is now known as the Castle of Cranendonck and is used for the official marriage ceremony. You can park near the given coordinate.

The information panel in front of the castle shows some routes. How many kilometres is the Cranendonck Route? ***A* = ...**

In 1996 some remains of the former castle were found in the back-garden. Nowadays some stone-filled items represent the outer walls. Also the old canals are represented by smaller stones.

WP2 | N 51° 18.(220+A)' - E005° 35.(100-A)3'

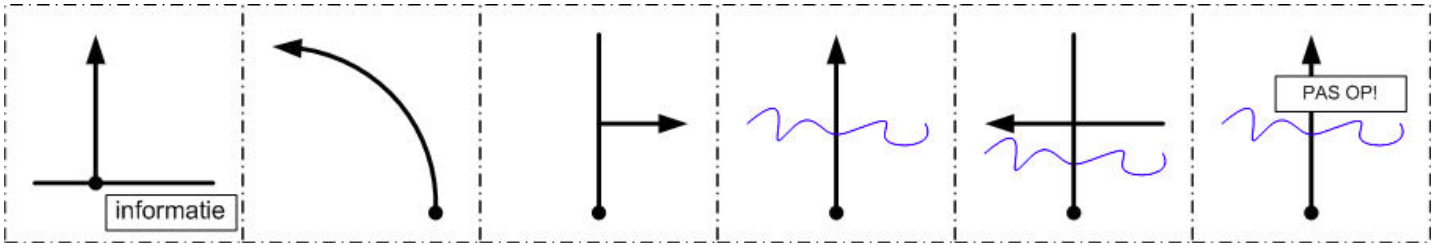

At this place the pasture is maintained in a natural way since 1997, which gives more flowers and more variety to this pasture. It looks really nice in spring.

Continue your walk on some smaller paths according to the given route.

- Pas Op "Sloot" gives 116
- Pas Op "Hier waak ik" gives 252
- Pas Op "Schrikdraad" gives 611

What text is on the sign at the back of the white tree? The white tree is in the middle of the path, right behind the bridge. ***B* = ...**

WP3 | N 51° 17.(925-B)' - E005° 36.(B)'

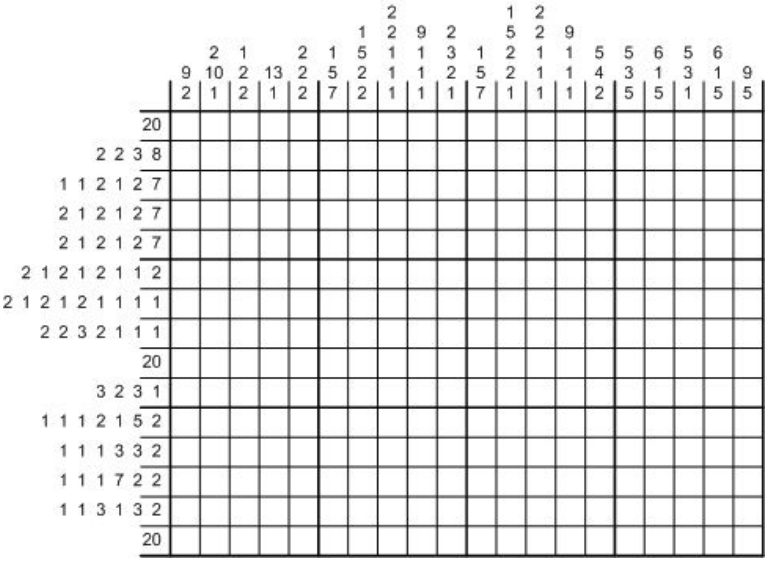

Find the 3 digit number behind an y-shaped tree. Go to the next point afterwards. ***C* = ...**

On your way (after passing the "knooppunt 58" sign) you will find a bench where you can solve the Japanese Puzzle quietly. Out of how many wooden beams consists the backrest? ***D* = ...**

WP4 | N 51° 17.(675-C)' - E005° 35.(353+C)'

Our village has lots of organizations and societies. Southern from the bench in somewhat open area used to be a police dog organization but its clubhouse has already disappeared. Use the answer to the puzzle to define the next location.
Walk further to the south and you will find the clubhouse Frere Jacques belonging to Scouting Budel, a buildig from 1996. Continue your walk on the paths and take a detour to get to another organiation.

WP5 | Japanese Puzzle

You are a guest at bee-keeper society "'t Wilgenroosje", established in 1921.

Because there was no real club-building, in 1986 a bee-hall was built. Also a nice garden with certain variety of flowers was constructed. The garden is called "Immenhof".

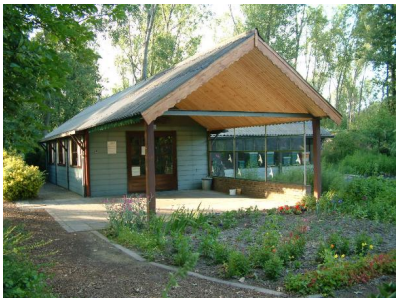

What is the width (mm) of the holes a "Rosse Metselbij" lives in? Answer can be found on the panel at the insect wall. ***K* = ...**

WP6 | N 51° 17.(C+A+A-B)' - E005° 35.0(K+1)0'

The council of Cranendonck provides several kinds of education. There are several schools for the youth and even the older people can get education in the evenings.

- L for driving licence (300)
- Milieu for environmental education (250)
- VMBO for grammar school (200)

What education (cryptical) can be followed here? Look for the blue sign! ***L* = ...**

WP7 | N 51° 17.(C-K)' - E005° 34.((3xL)+(10xK)+(2xD))'

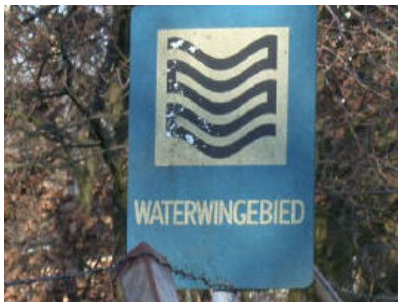

Drinking water in Noord-Brabant comes from the ground. Brabant Water gets this water from certain natural areas. De quality of the water depends on the protection of that area.

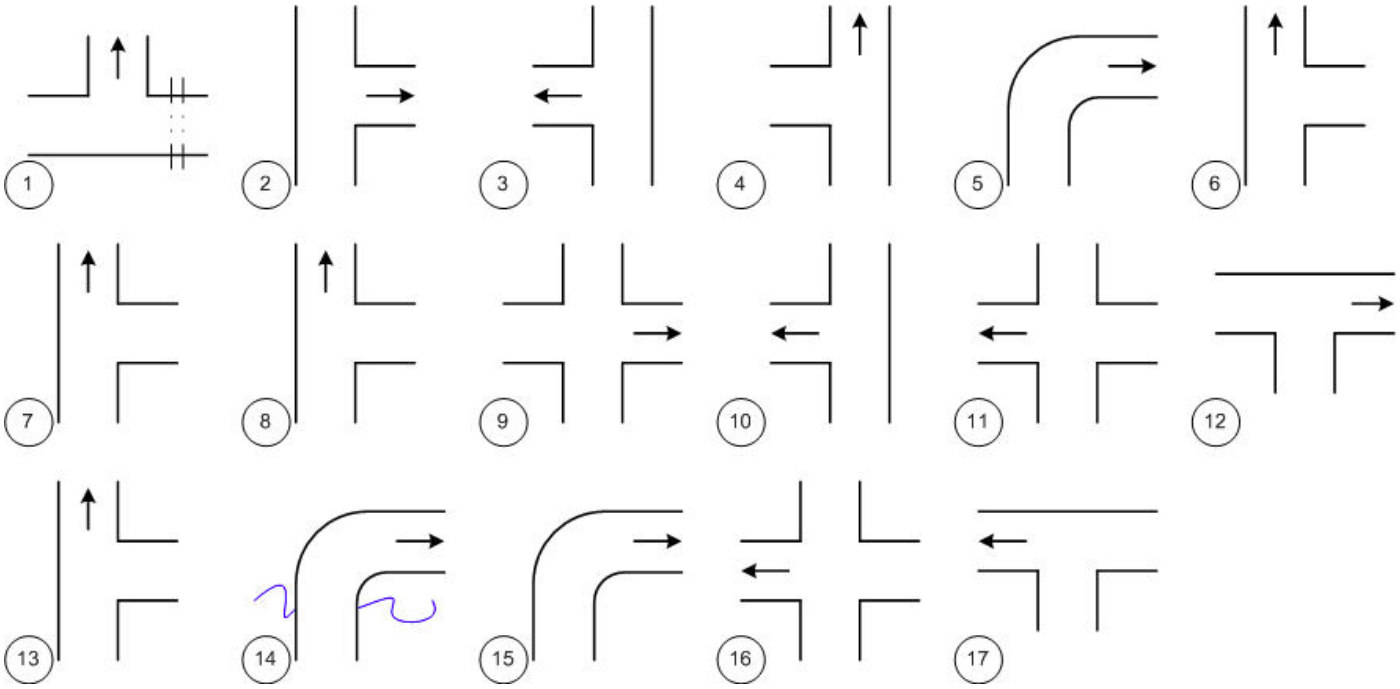

Follow the route below to finish at a water-level indicator. What is the highest value? ***M* = ...**

WP8 | N 51° (20585-M)' - E005° (33111+M)'

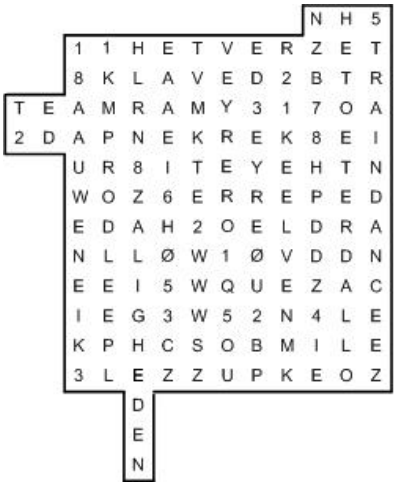

The next point will take you to a hidden entrance of a park with various benches. The entrance is recognised by a standing square pole. Sit down and relax in the park and solve the puzzle below. The left-over characters give you a solution.

Find the cache-names in the field

1268	Peeldorp
8 Zaligheden	Que
Auweneik	Raindance
De Perre	TB2 De Valk
H2O	Theyeti 8
Het Oeterdal	Team Ramy 3
Het Verzet	WWW2
KEELVEN	ZddP
Kerkenpad 2	ZEE
Limbosch	Zoekpuzzel

The park also shows you various trees. Which tree has 3 square poles near it? One of which has a red/yellow indication. ***P* = …**

- Betula (4)
- Hippocastanum (5)
- Sorbus Aucuparia (6)

WP9 | Word Search Puzzle

At the location where ditches come together used to be a metal object. The object is gone but there is still a yellow stone. What digit can be found the most as part of the telephone number? ***T* = ...**

CACHE | N 51° 18.((M+P+T)-(CxK)-(A+B))' - E005° 3(P).(T)(K+P+T)'

Take the step into the field (left from the object: watch out; it can be slippery). You are allowed to walk through the field where crops are growing in the first part. The second part is still grass.
The cache is found about 10 metres behind the concrete poles.

The End

The organization hopes you enjoyed this tour through The Landscape Park. Questions/remarks can be made in the guestbook or at geocaching.com.

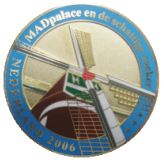

Team Aragorn
gold

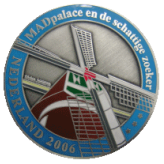

GeoGeldrop
silver

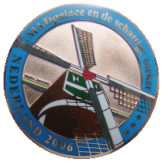

@rend
bronze

Appreciation goes to Mrs Vermeulen from the council Cranendonck for the authorisation of this cache. Furthermore we want to thank FerryStreens and TheFalcon for testing the instructions. A big hand goes to FairyGlitters for reviewing the translation.

Good Bye!